IDENTIFY THE **INTERVALS**

An **INTERVAL** is the distance between notes.

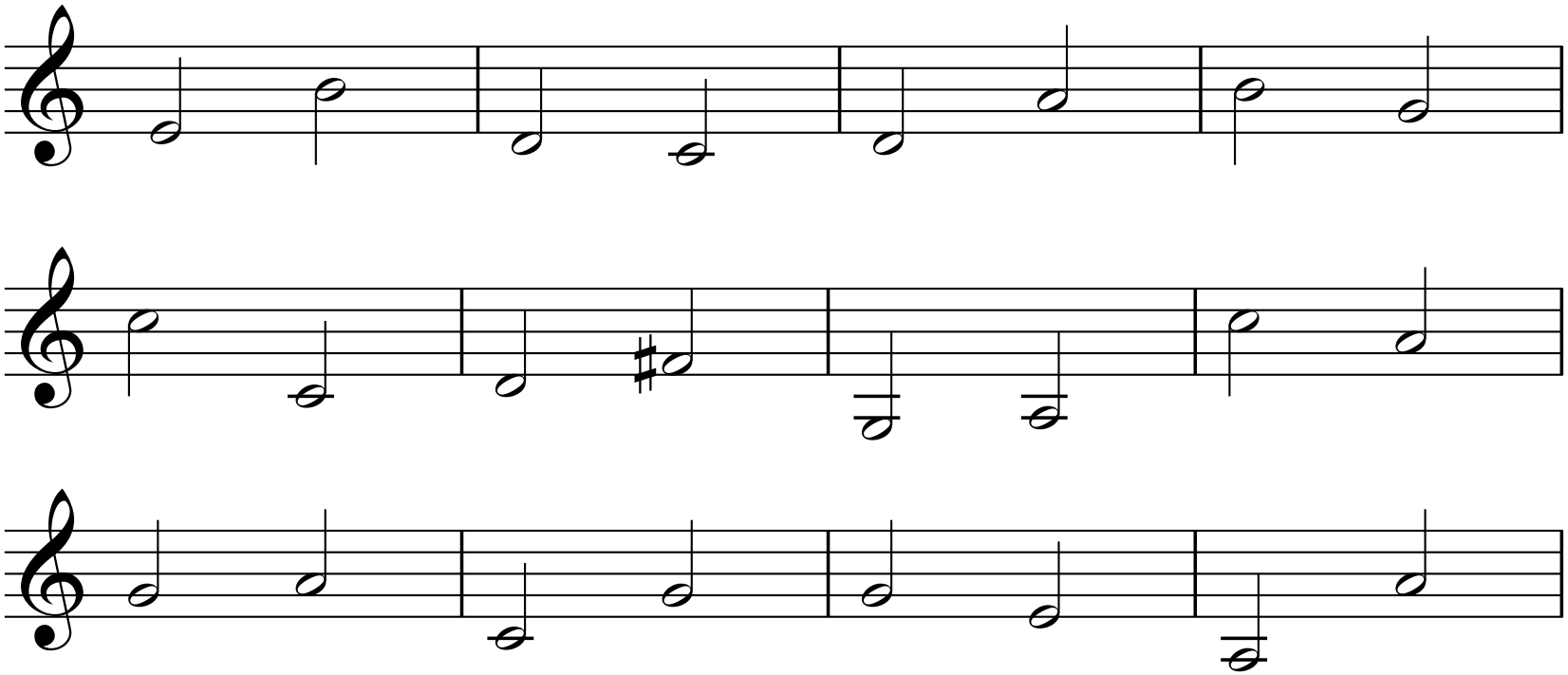

Identify if each measure shows a step (2nd), skip (3rd), fifth, or octave.
You can use the numbers 2, 3, 5 and 8 for your answers.

Extension: You teacher will play some of the intervals on this page. See how many you can identify by ear!

© Creative Keys
www.ukuleleforchildren.com